tel wat je ziet

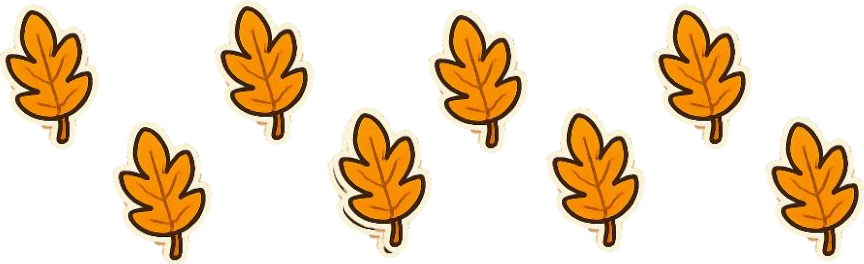

...

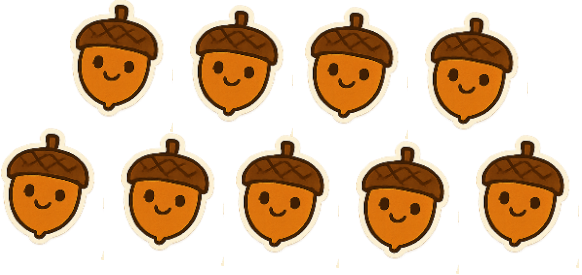

...

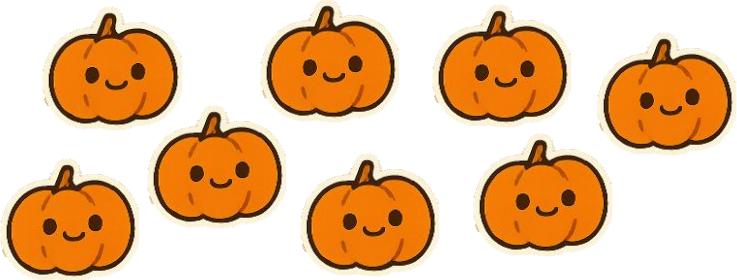

...

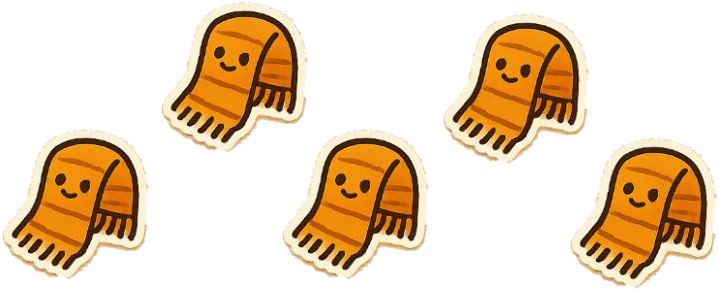

...

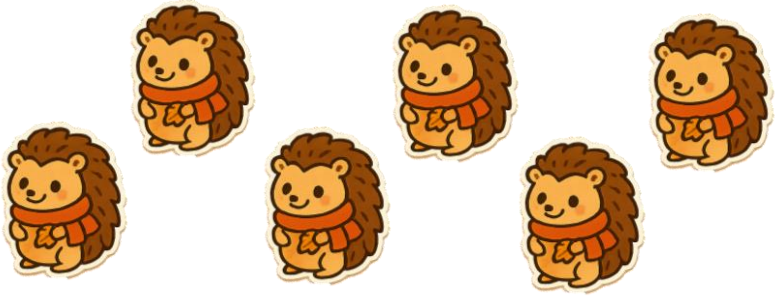

...

omcirkel het juiste aantal

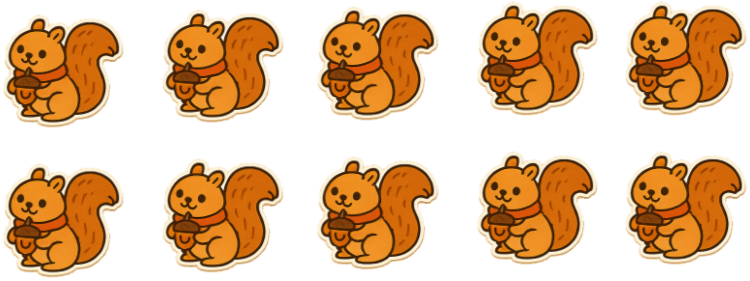

6

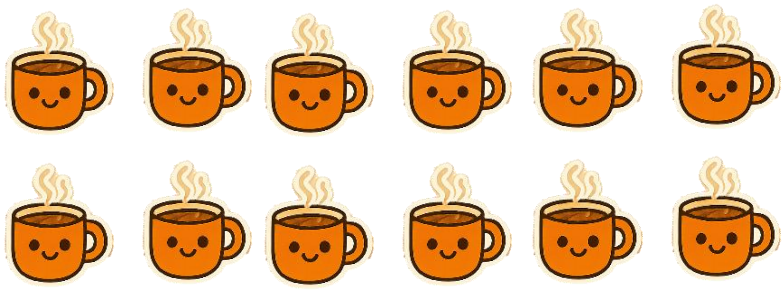

9

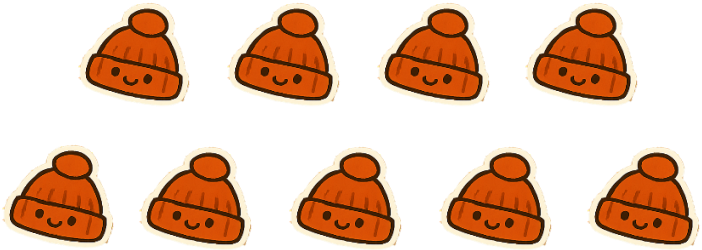

5

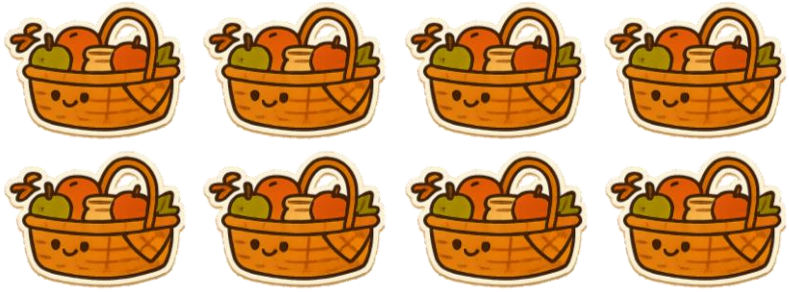

8

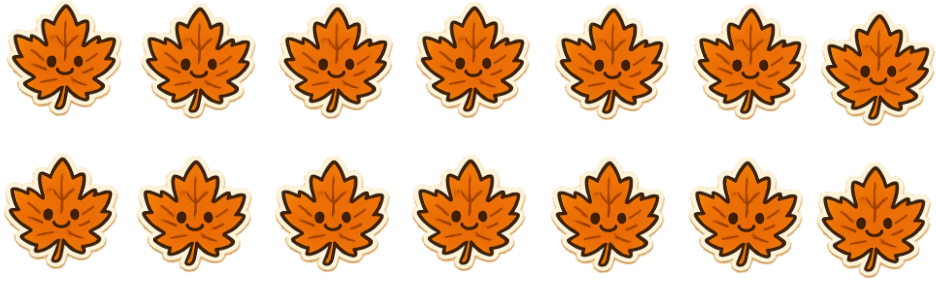

12

maak de som en reken uit

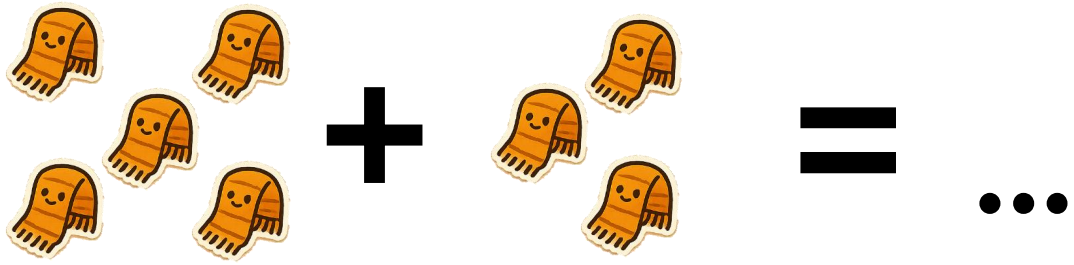

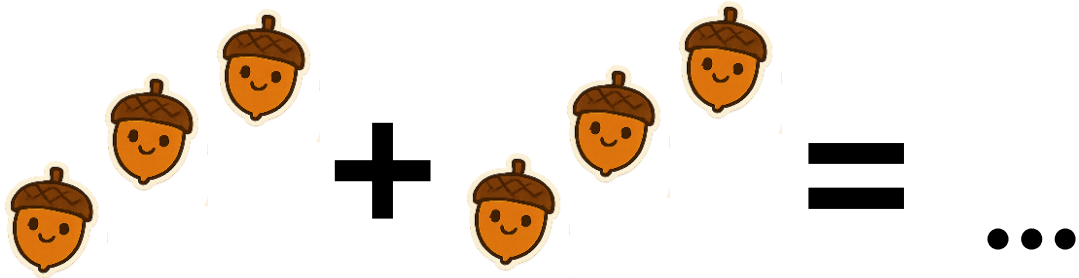

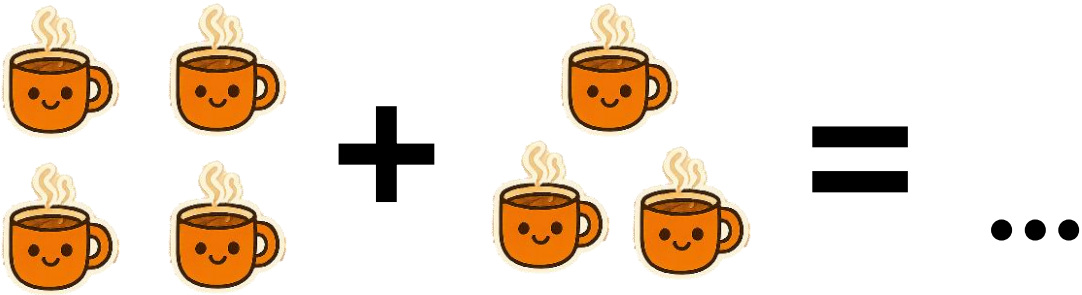

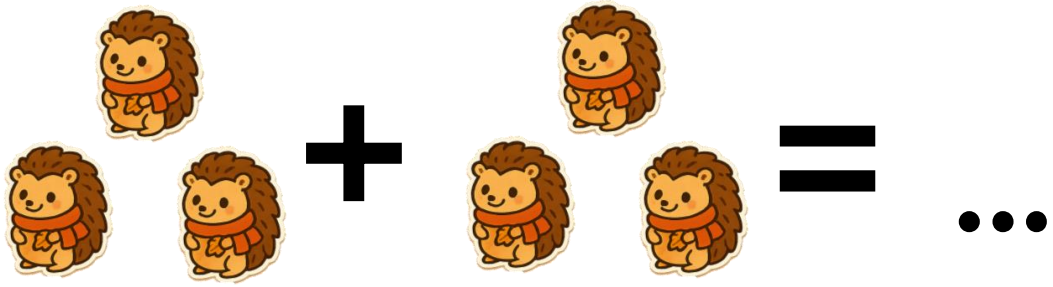

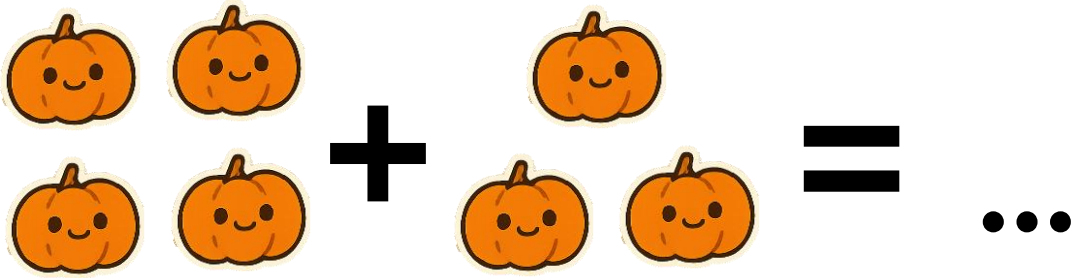

maak de som en reken uit

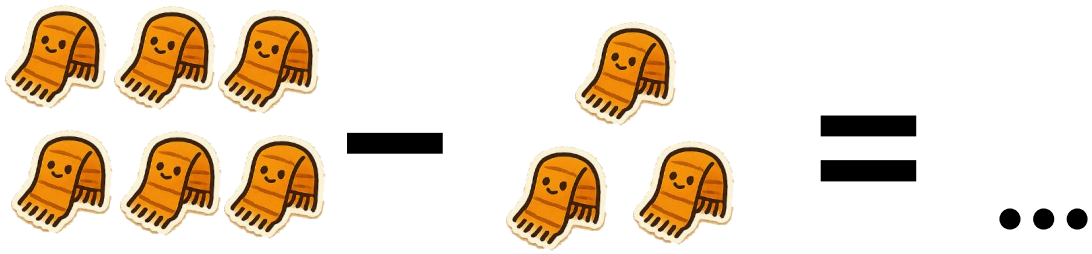

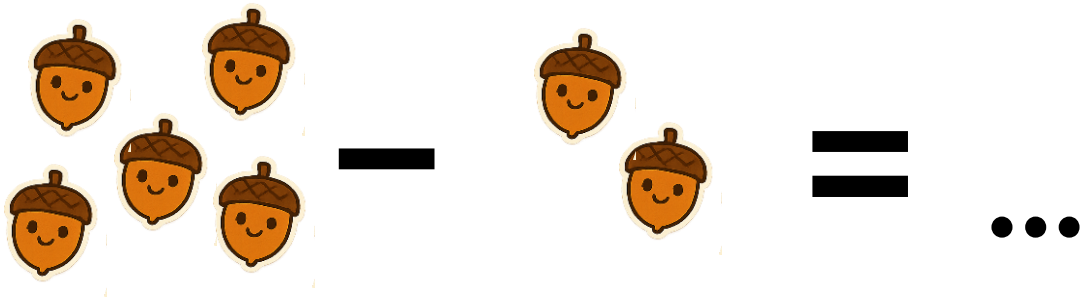

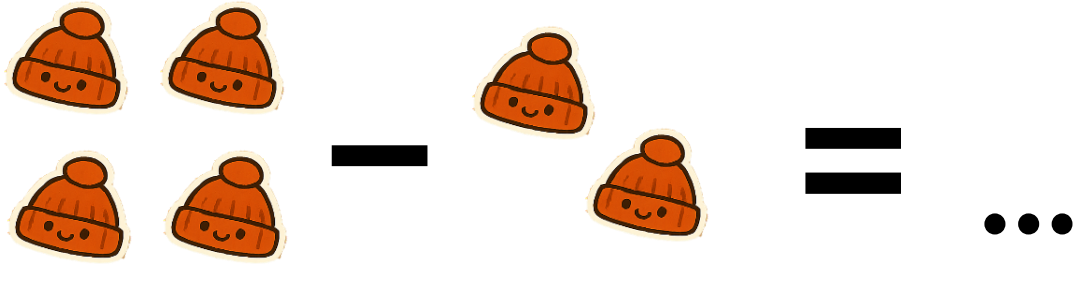

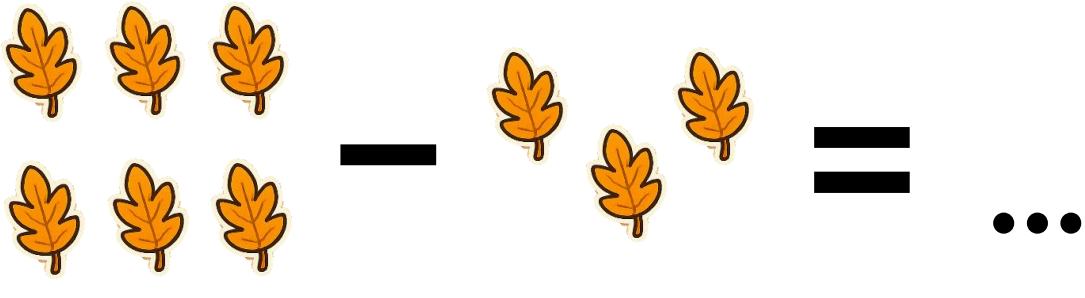

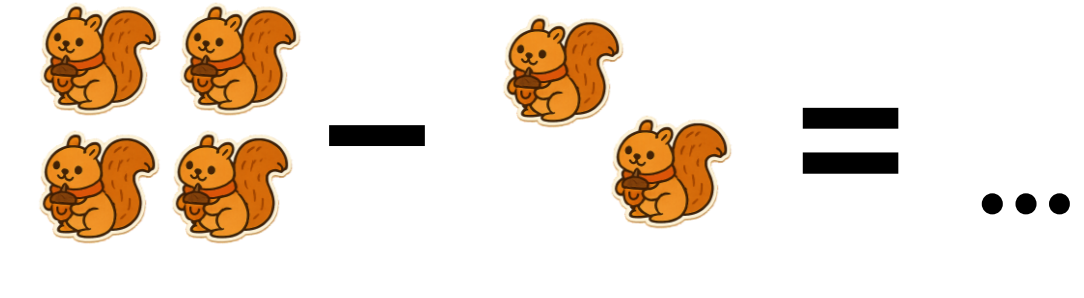

aan welke kant zijn er meer?

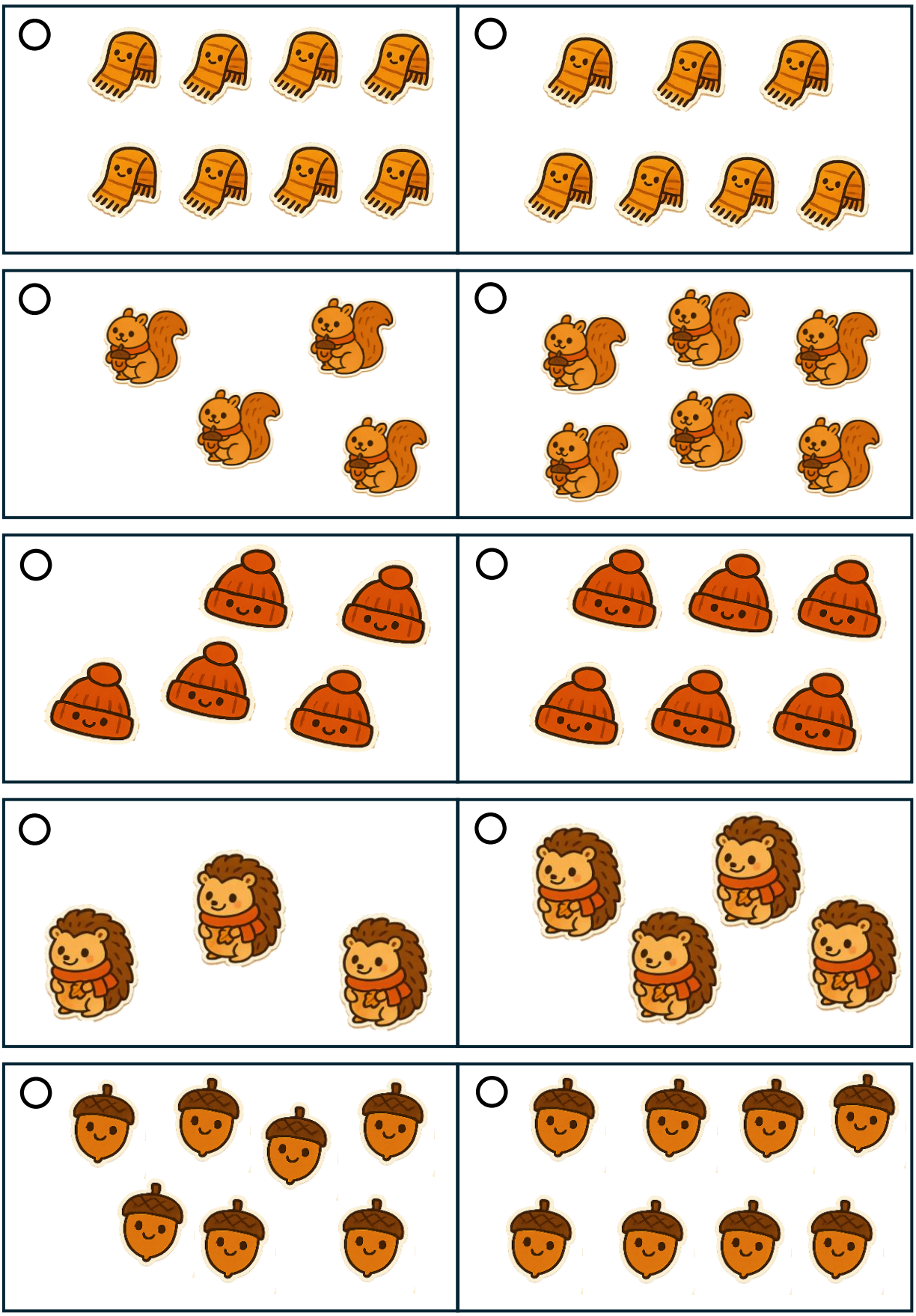

trek een lijn naar het juiste cijfer

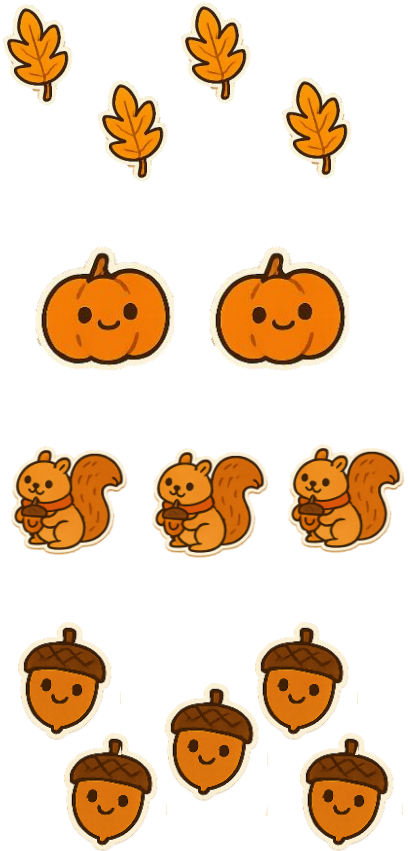

- 2
- 4
- 5
- 3

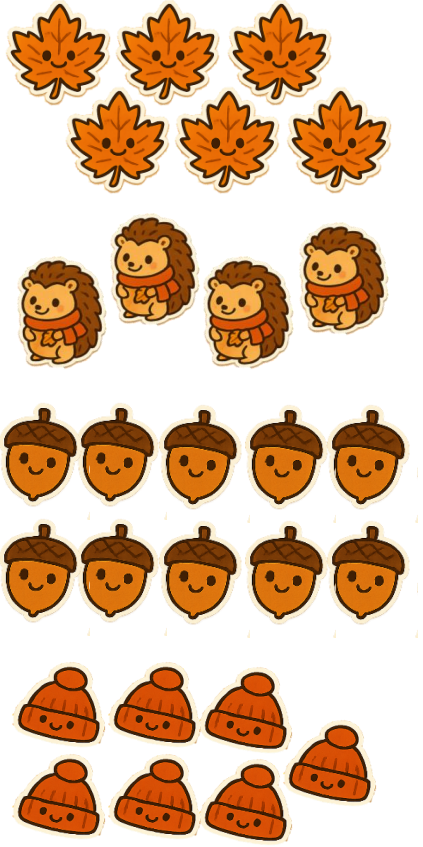

- 4
- 7
- 6
- 10

Klasklaar.nl